MEDIDAS DE LONGITUD

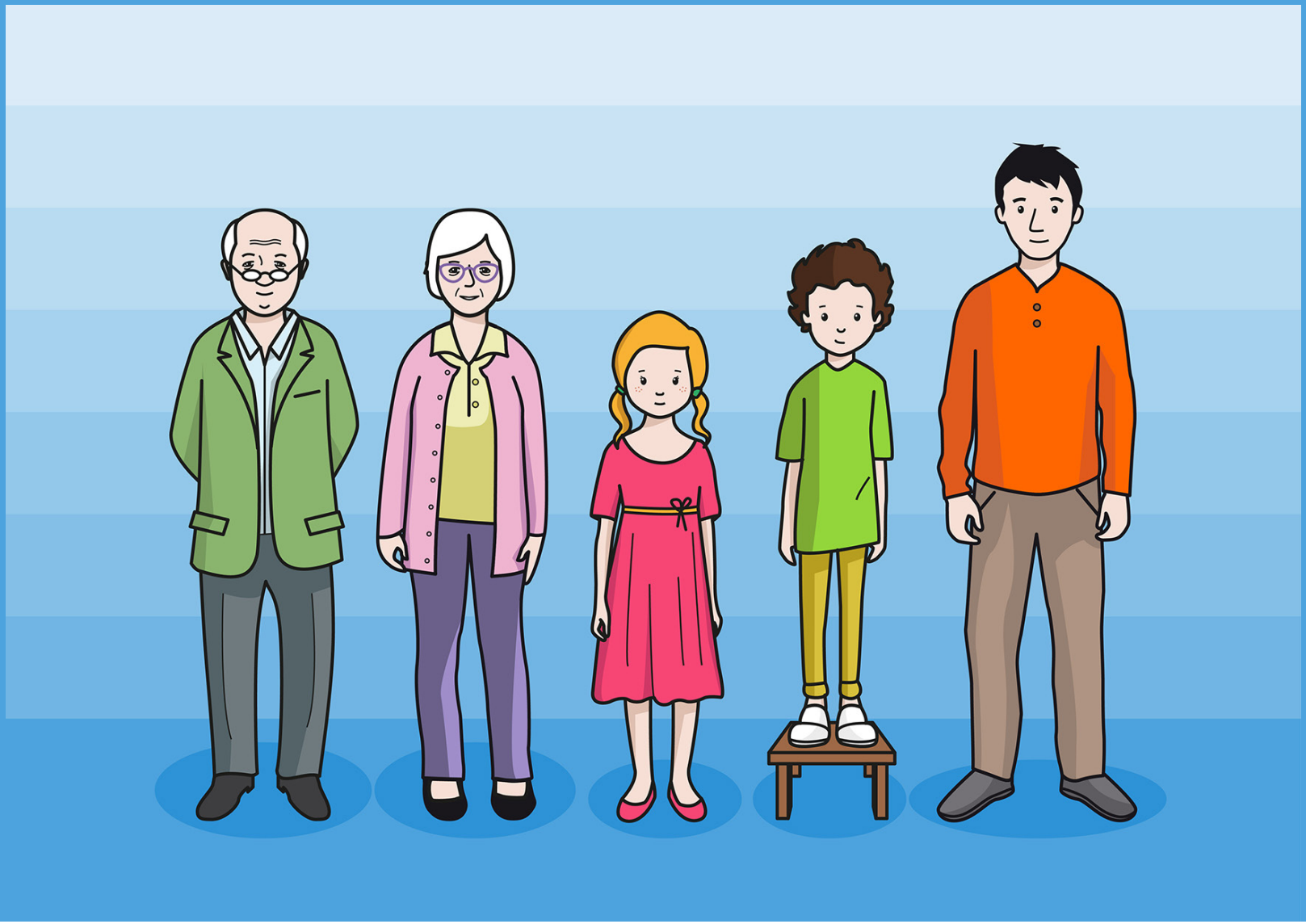

Diferencia longitudes mediante las diferentes estaturas de las personas.

Fotografías #Soyvisual - Licencia: CC (BY-NC-SA).
Material creado por Tropical (tropicalestudio.com)

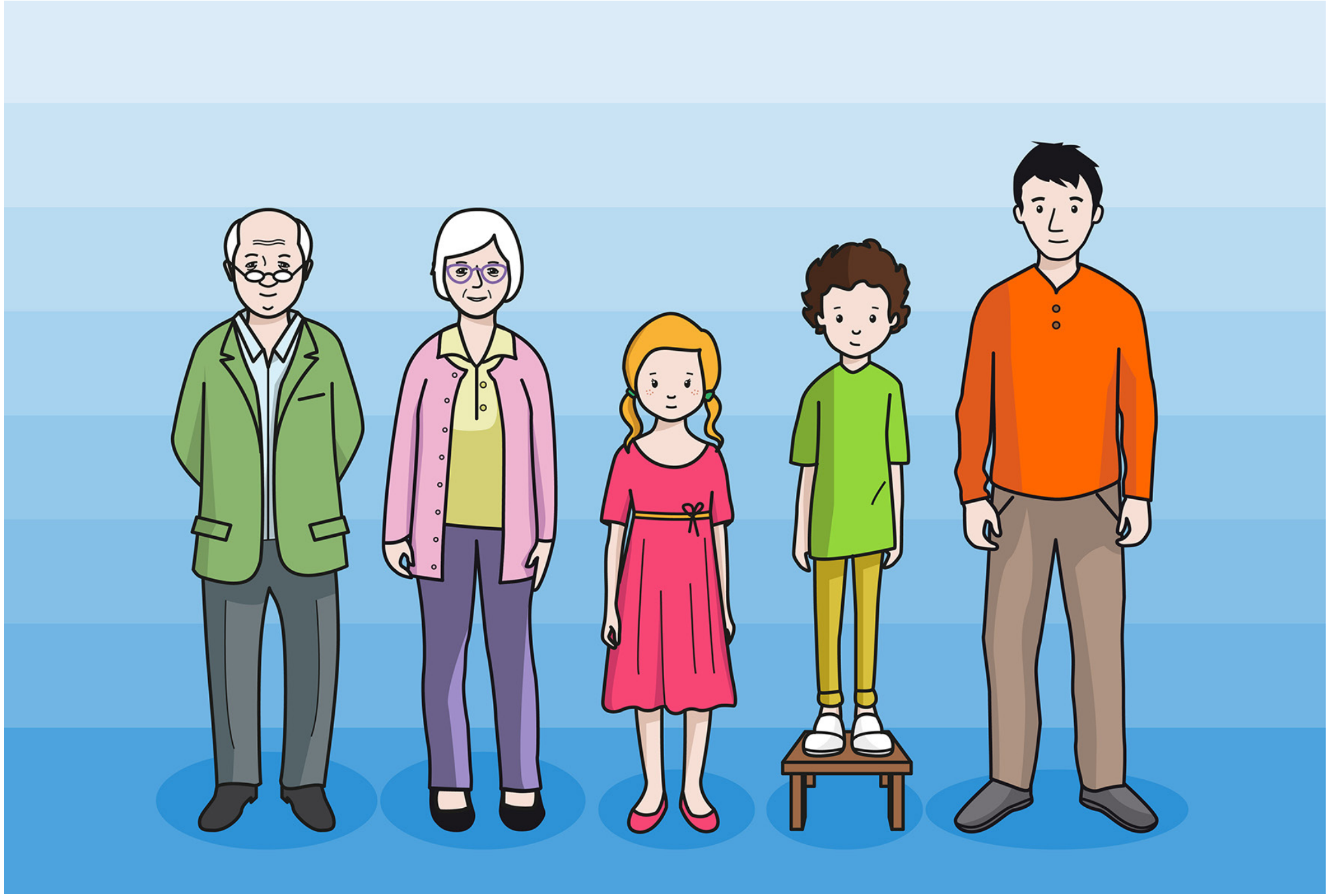

1- ¿Quién de las 5 personas es la más alta?

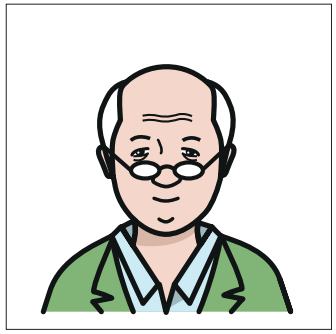

ABUELO

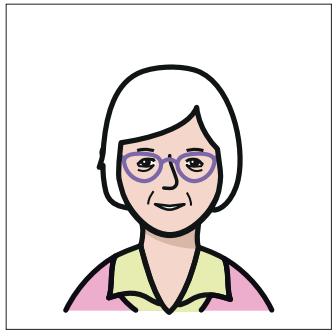

ABUELA

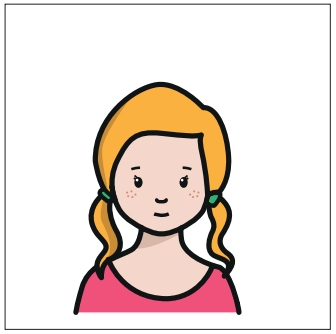

NIÑA

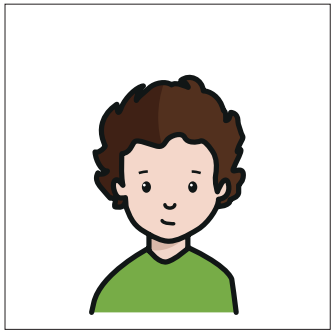

NIÑO

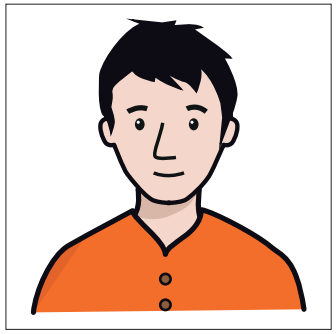

PADRE

2- ¿Quién es más alto?

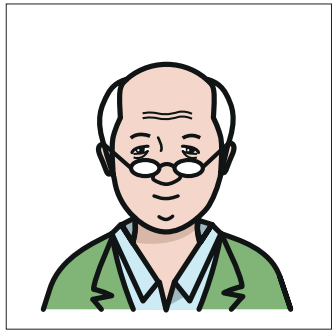

ABUELO

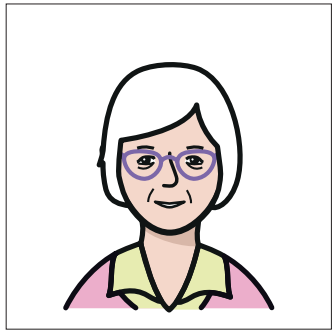

ABUELA

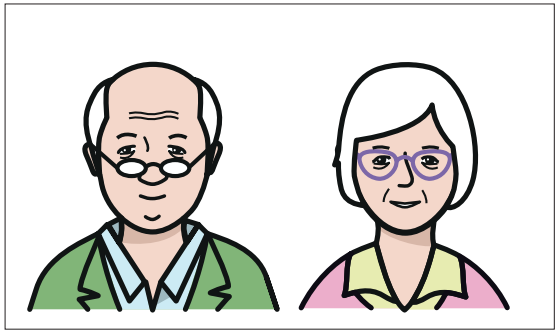

SON IGUALES

Fotografías #Soyvisual - Licencia: CC (BY-NC-SA).
Material creado por Tropical (tropicalestudio.com)

3- ¿Quién es más bajo?

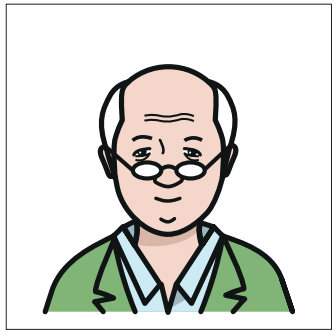

ABUELO

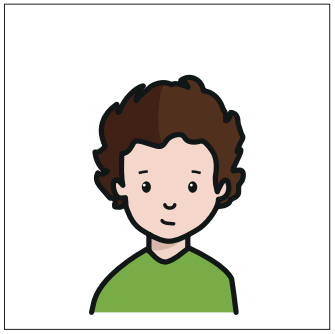

NIÑO

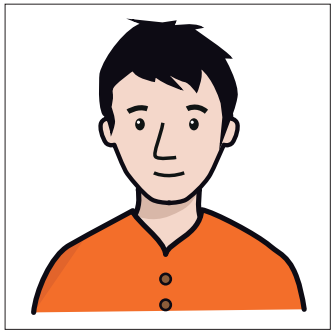

PADRE

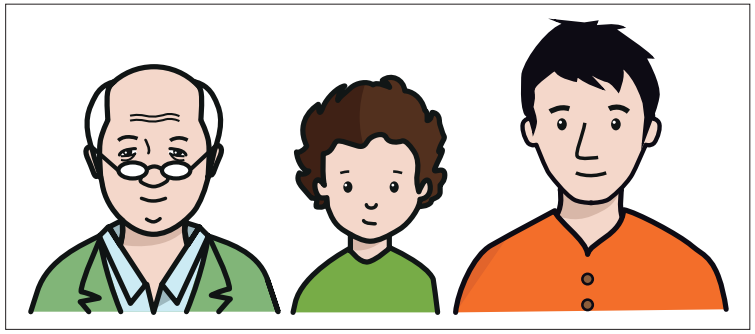

SON IGUALES

4- ¿Quién es más bajo?

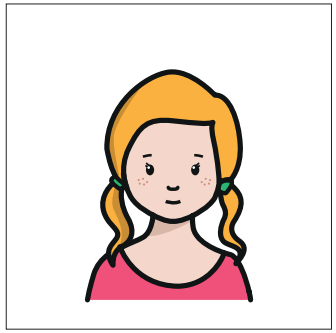

NIÑA

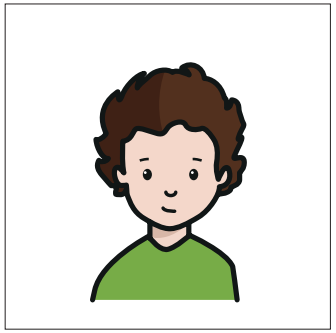

NIÑO

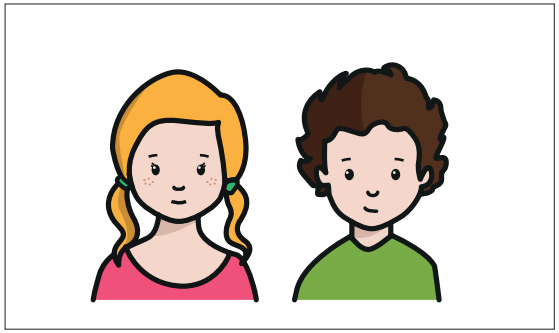

SON IGUALES

Fotografías #Soyvisual - Licencia: CC (BY-NC-SA).
Material creado por Tropical (tropicalestudio.com)

5- ¿Quién es más alto?

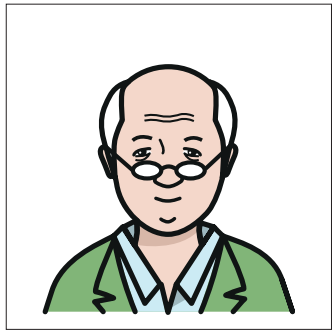

ABUELO

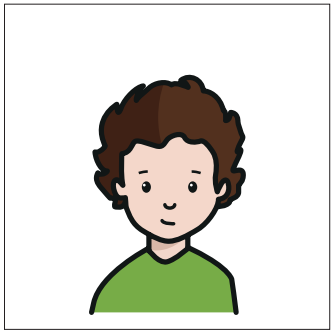

NIÑO

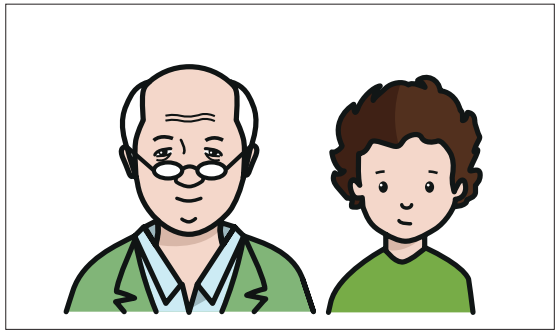

SON IGUALES

6- ¿Quién es más alta?

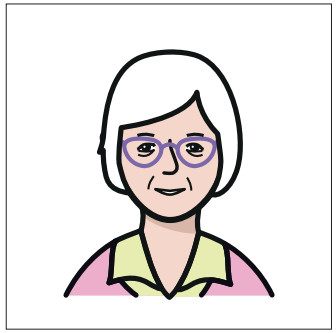

ABUELA

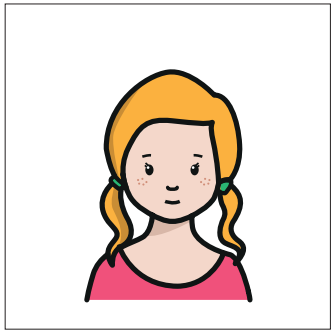

NIÑA

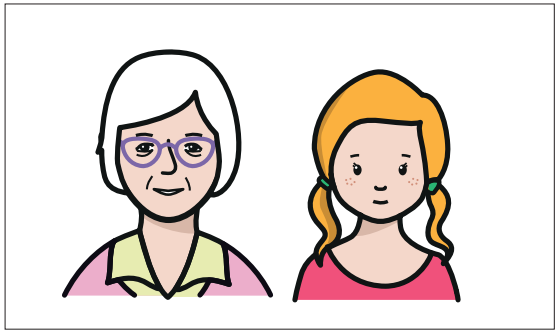

SON IGUALES

Fotografías #Soyvisual - Licencia: CC (BY-NC-SA).
Material creado por Tropical (tropicalestudio.com)

7- ¿Quién es más bajo?

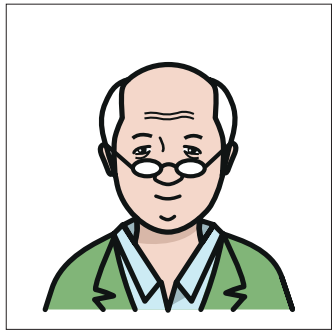

ABUELO

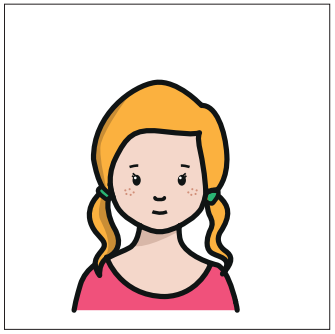

NIÑA

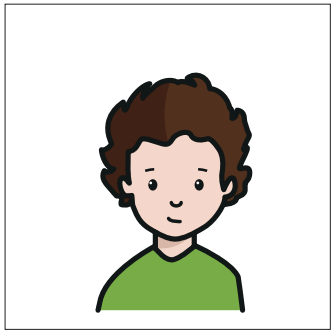

NIÑO

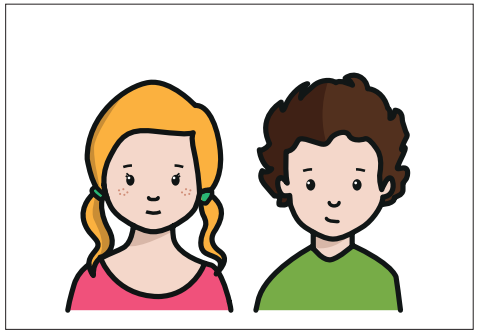

LOS NIÑOS

8- ¿Quién es más alto?

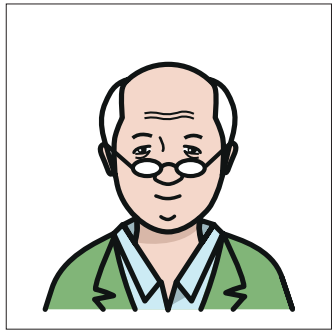

ABUELO

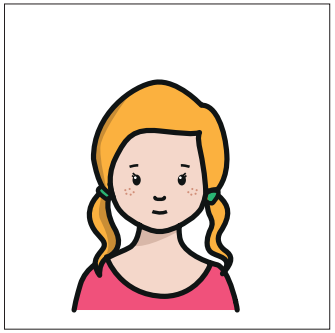

NIÑA

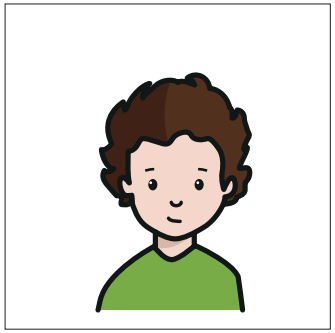

NIÑO

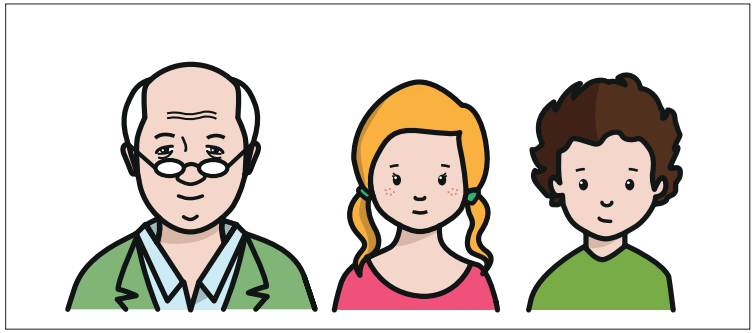

SON IGUALES

Fotografías #Soyvisual - Licencia: CC (BY-NC-SA).
Material creado por Tropical (tropicalestudio.com)

9- ¿Quién es el mediano?

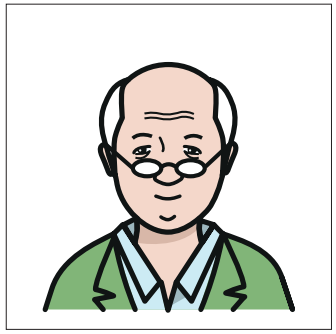

ABUELO

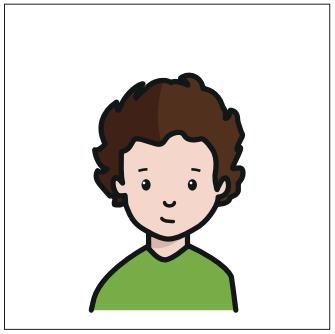

NIÑO

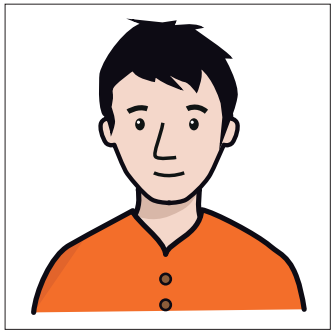

PADRE

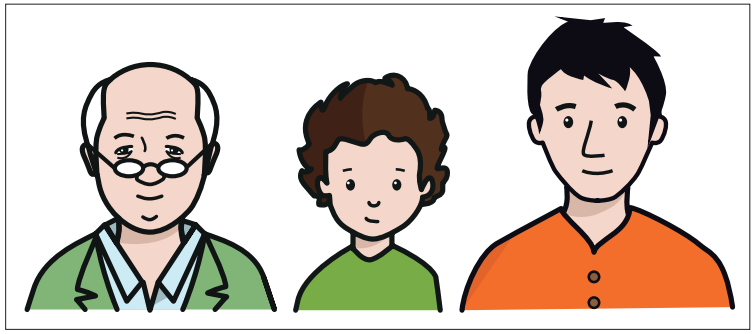

SON IGUALES

10- ¿Quién es el mediano?

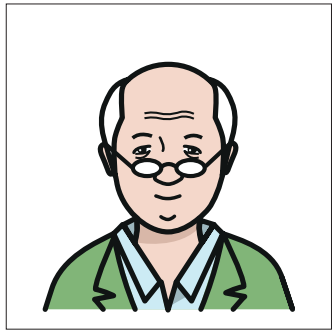

ABUELO

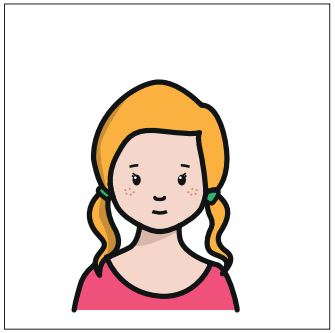

NIÑA

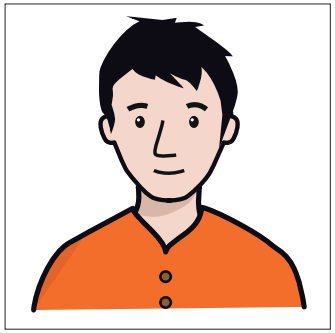

PADRE

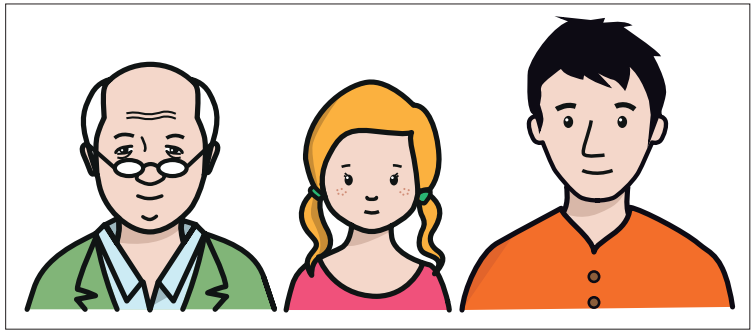

SON IGUALES

Fotografías #Soyvisual - Licencia: CC (BY-NC-SA).
Material creado por Tropical (tropicalestudio.com)

11- ¿Quién es el mediano?

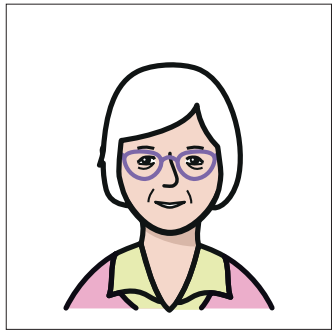

ABUELA

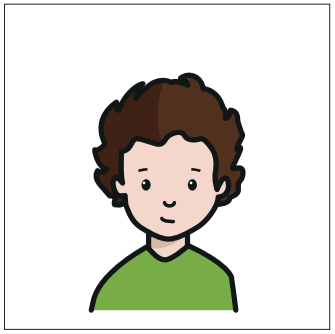

NIÑO

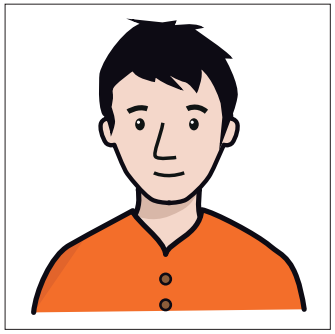

PADRE

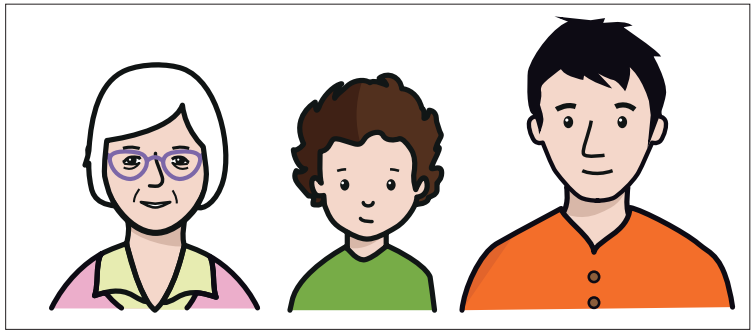

SON IGUALES

12- ¿Quién es el mediano?

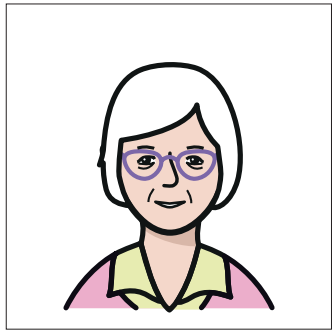

ABUELA

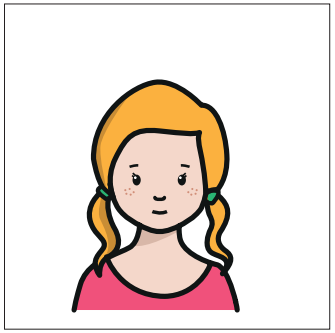

NIÑA

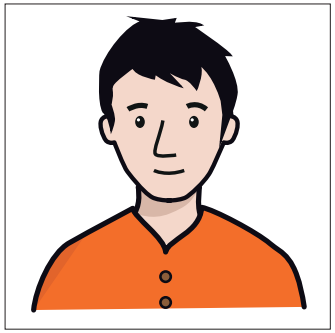

PADRE

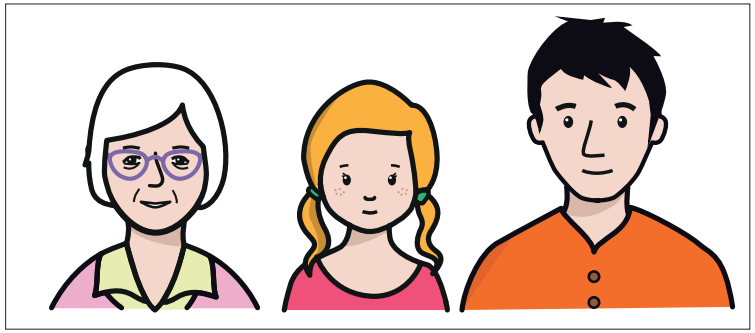

SON IGUALES

Fotografías #Soyvisual - Licencia: CC (BY-NC-SA).
Material creado por Tropical (tropicalestudio.com)

13- ¿Quién es más bajo?

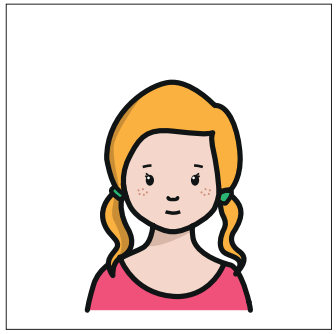

NIÑA

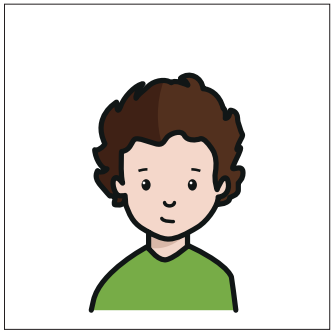

NIÑO

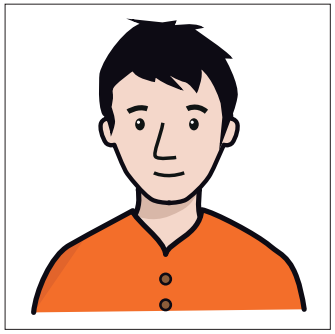

PADRE

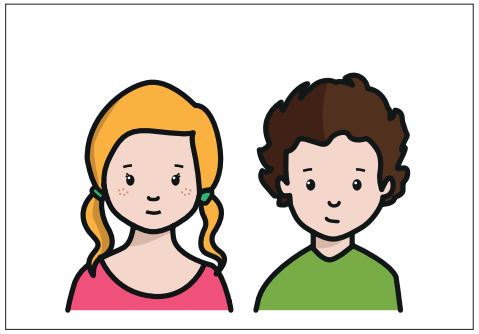

LOS NIÑOS

14- ¿Quién es más alto?

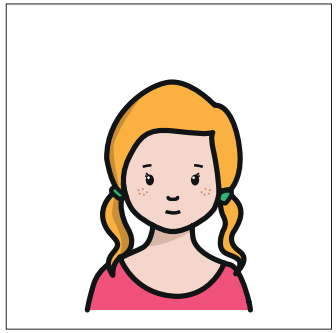

NIÑA

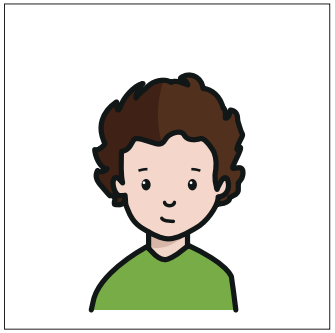

NIÑO

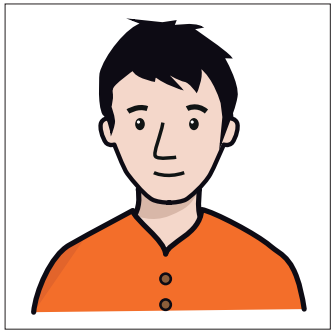

PADRE

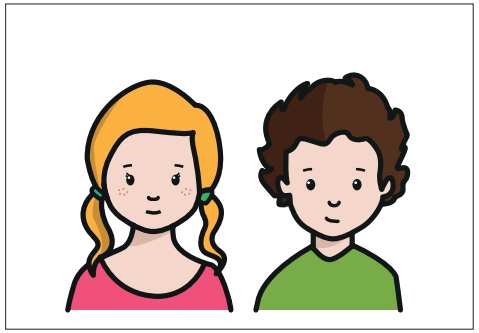

LOS NIÑOS

Fotografías #Soyvisual - Licencia: CC (BY-NC-SA).
Material creado por Tropical (tropicalestudio.com)