Nombre:

Cuenta peces

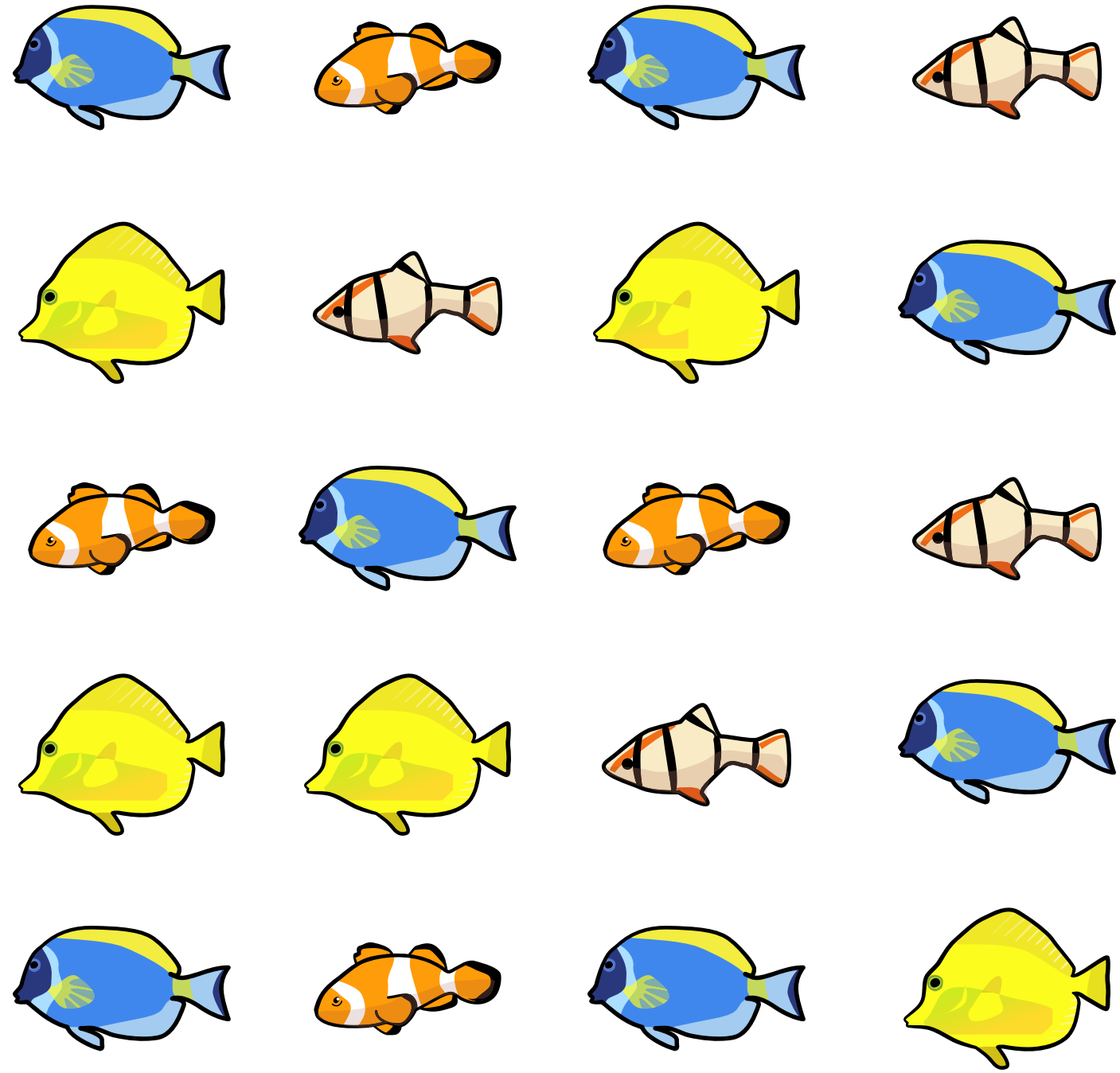

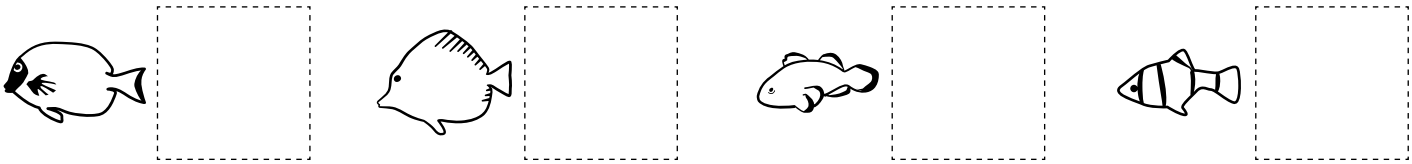

Recursos: #Soyvisual (http://www.soyvisual.org) Fundación Orange. Licencia: CC (BY-NC-SA).
Material creado por Tropical (tropicalestudio.com).

Nombre:

Suma peces

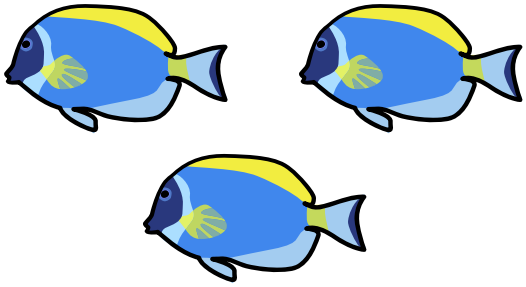

2 + 1 =

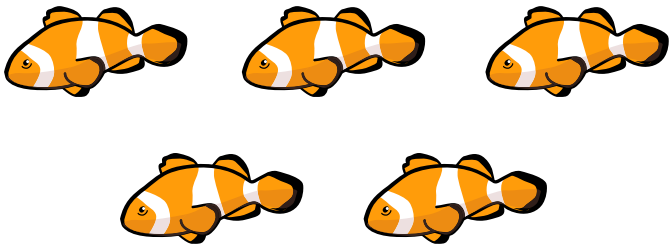

3 + 2 =

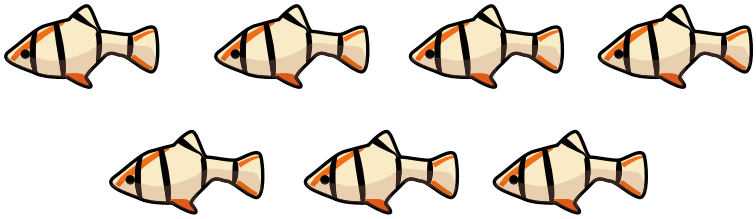

4 + 3 =

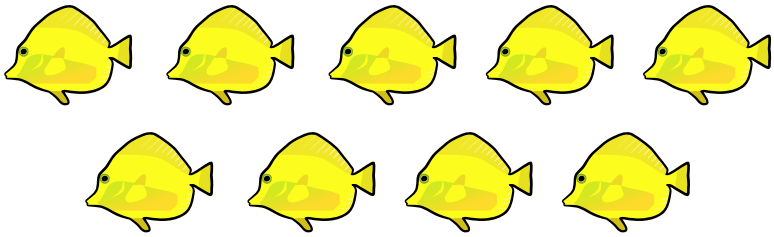

5 + 4 =

Recursos: #Soyvisual (http://www.soyvisual.org) Fundación Orange. Licencia: CC (BY-NC-SA).
Material creado por Tropical (tropicalestudio.com).